MOVING SHAPES

INSTRUCTIONS

Identify how the shapes have moved.

1.

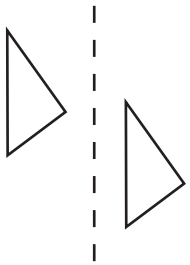

What movement does this picture show?

a. flip
b. turn
c. slide

2.

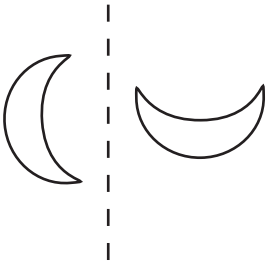

What movement does this picture show?

a. flip
b. turn
c. slide

3. Which picture shows a flip?

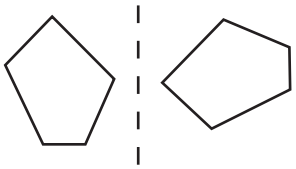

a.

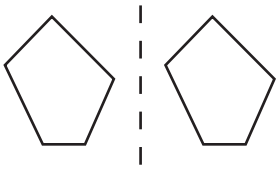

c.

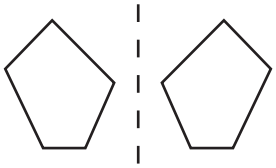

b.

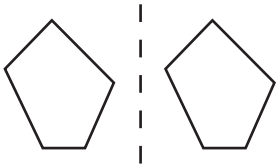

d.

4. Draw this triangle flipped across the line.

5. Use the point to draw this shape turned to the right.

The Princeton Review is not affiliated with Princeton University. Copyright © 2020 by TPR Education IP Holdings, LLC. All Rights Reserved.